Antonine Sisters School(Jamhour)

Name: …… **Date: ……**

Grade 1 …..

Math Exercises
Numbers from 1 to 9

1.

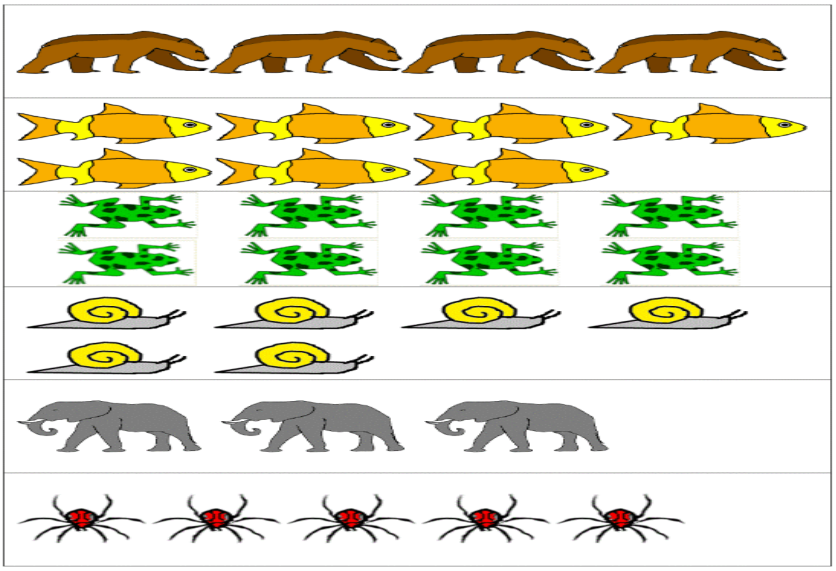

Join the numbers to the matching shapes.

3
4
5
6
7
8

2. **Count the shapes and write the answer on the line.**

a. ○ ○ ○ ○ _____

b. ♡ ♡ ♡ ♡ ♡ ♡ ♡ _____

c. △ △ △ △ △ _____

3. **Color the small number.**

a. (5) (8)

b. ♡ 9 ♡ 7

c. (6) (4)

d. 3 2

4.

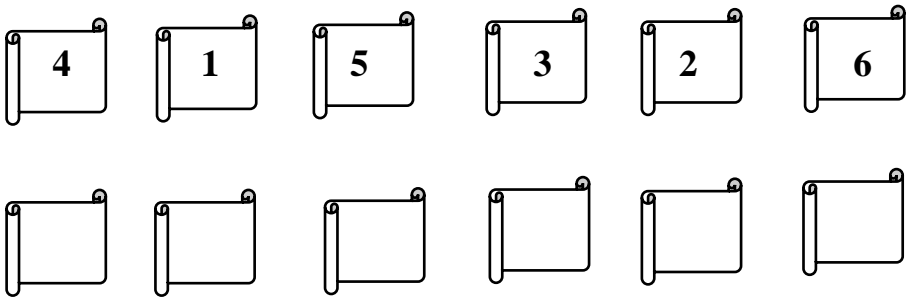

Put the numbers in order start with the smallest number.

5. **Write the numbers in words.**

One: _____ _____

Two: _____ _____

Three: _____ _____

Four: _____ _____

Five: _____ _____

6.

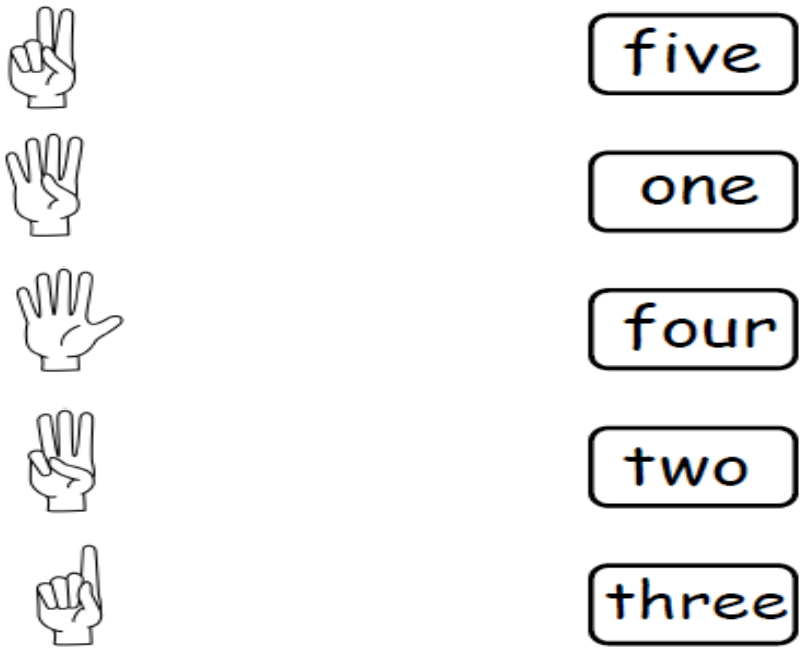

Draw a line from the hands to the matching number words.

7. Draw the corresponding number of flowers.

3	
5	
1	

8. Draw and color the missing candles on the birthday cakes.

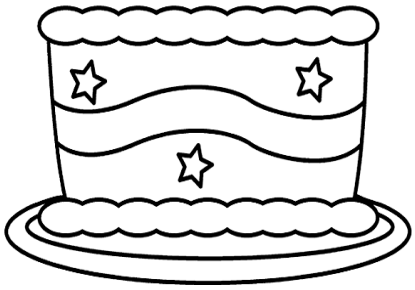

4 years

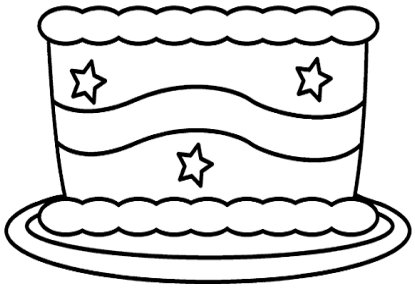

5 years

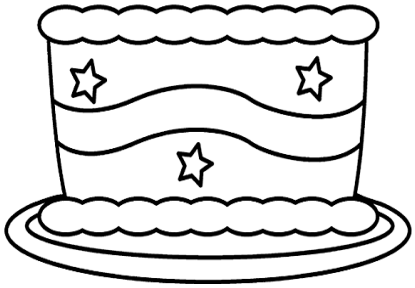

6 years